UVA WELLASSA UNIVERSITY OF SRI LANKA
LIBRARY

# Uva Wellassa University, Sri Lanka
## End Semester Examination – January 2010
## SCT 262-3 Engineering Physics (repeat)

Time: Three (03) hours

---

Total 05 questions
Answer **all** questions
Clearly state any assumptions made
You can assume any missing data
Tables of properties are provided in the exam hall

---

01) I. Define the following processes:
   a) Isothermal process
   b) Isobaric process
   c) Isochoric process
   d) Adiabatic process

(06marks)

II. A rigid tank with a volume of 2.5 $m^3$ contains 15 kg of saturated liquid – vapor mixture of water at 75°C. Now the water is slowly heated. Determine the temperature at which the liquid in the tank is completely vaporized. Also, show the process on a T-v diagram with respect to saturation lines.

(07marks)

III. A frictionless piston-cylinder device contains 2 kg of nitrogen at 100 kPa and 300 K. Nitrogen is now compressed slowly according to the relation $Pv^{1.4}$ = constant until it reaches a final temperature of 360 K. Calculate the work input during the process.

(07 marks)

02) I. List out the three common type of manometers with advantages and disadvantages of them.

(06 marks)

II.

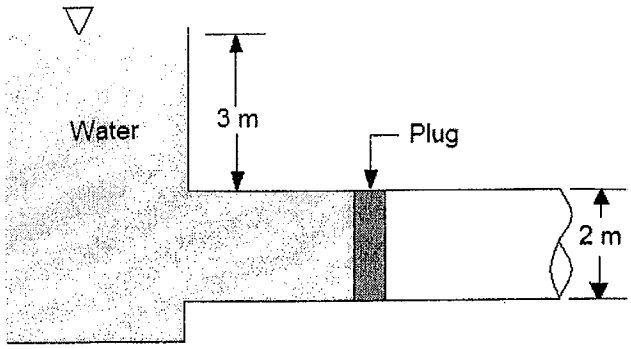

**Fig Q 02(a)**

A large, open tank contains water and is connected to a 2 m diameter conduit as shown in fig Q 02(a). A circular plug is used to seal the conduit. Determine the magnitude, direction and location of the force of the water on the plug.



5

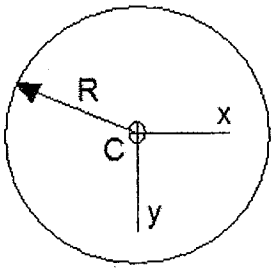

Data: Use the following geometric property of circle

$$I_{xc} = I_{yc} = \frac{\pi R^4}{4}$$

$$I_{xyc} = 0$$

(07 marks)

III.

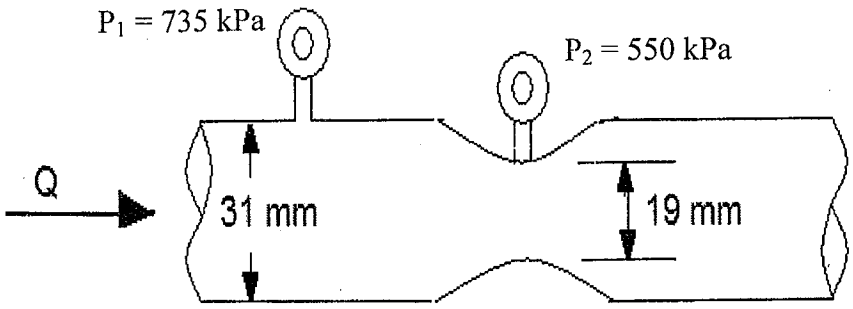

**Fig Q 02(b)**

(07 marks)

Calculate the water flow rate through the venturi meter shown in Fig Q 02(b), if ideal conditions exist.

03)

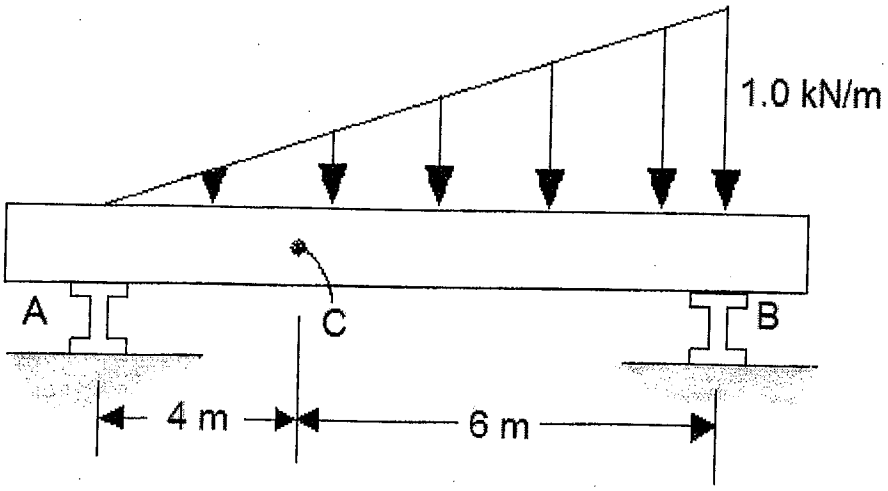

**Fig Q 03(a)**

(08 marks)

I. The beam supports the distributed load as shown in Fig Q 03(a). Determine the resultant internal loadings acting on the cross section through point C. Assume the reactions at the supports A and B are vertical.

II. Define the terms Normal stress, Normal strain, Shear stress and Shear strain.

(06 marks)

III.

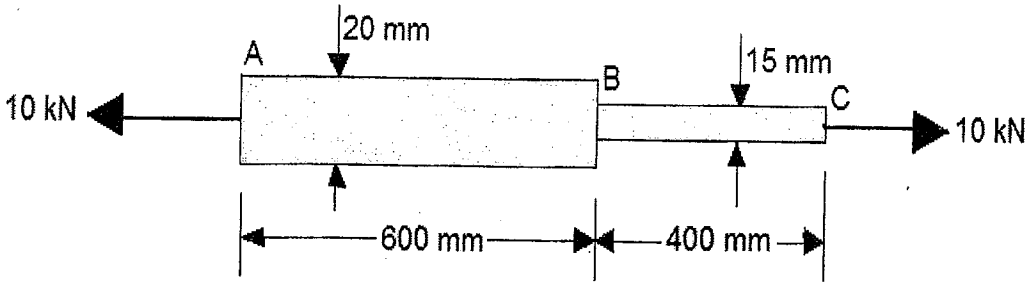

**Fig Q 03(b)**

(06 marks)

An aluminum rod shown in Fig Q 03(b) has a circular cross section and is subjected to an axial load of 10 kN. Determine the normal stress developed in the rod AB and BC.

04)

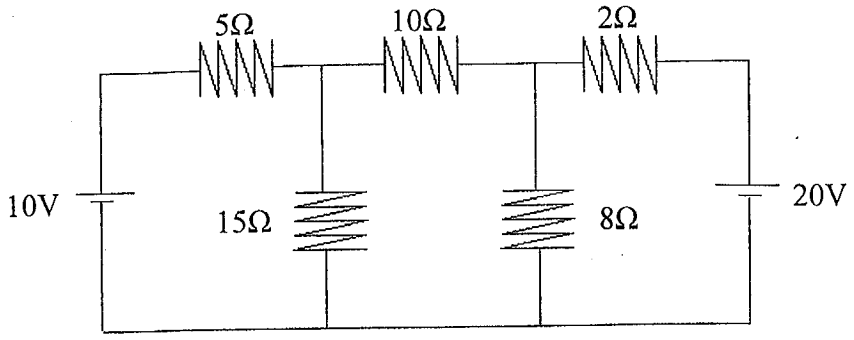

**Fig Q 04**

I. Find the current in 8Ω resistor (Fig Q 04) using Thevenin's theorem.

(05mark

II. What is the functionality of commutator in a DC generator.

(05 mar

III. Discuss the advantages and disadvantages of series generator and shunt generato

(05 mark

IV. 4-pole lap wound shunt generator has a useful flux per pole of 0.07 Wb. T armature winding consists of 220 turns each of 0.004Ω resistances. Calculate t terminal voltage when it rotates at 900 rpm and draws an armature current 50 A.

(05 mar

05) I. Write down diode equation.

(04 mar

II. Prove that a real diode can be modeled by an ideal diode in series with a volt source.

(04 mar

III. According to the diode model described in part II, draw the expected output following circuit (Fig Q 05(a))